Types of Chemical Reactions **Name:** _____

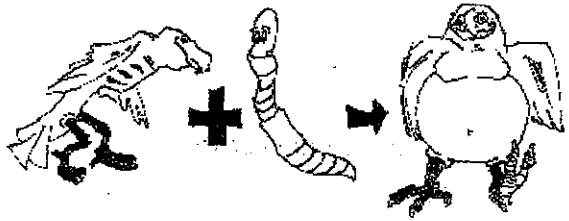

Describe the chemical reaction illustrated below each diagram:

_____

_____

_____

Type of reaction: _____

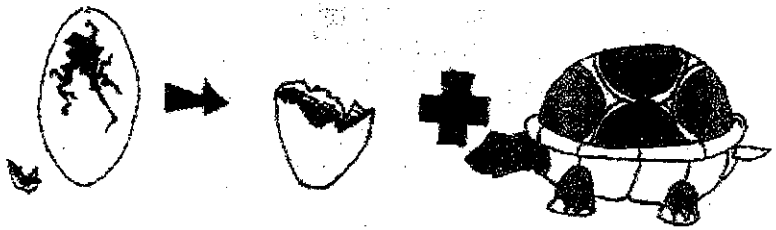

_____

_____

_____

Type of reaction: _____

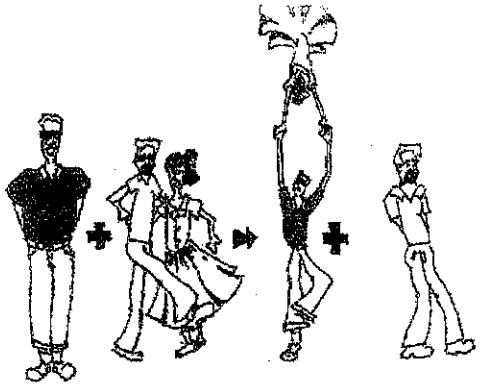

_____

_____

_____

Type of reaction: _____

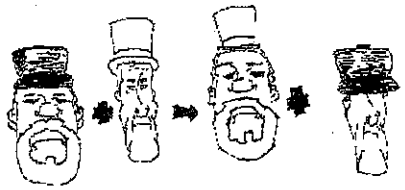

_____

_____

_____

Type of reaction: _____